Mehr, gleichviel oder weniger?

Sind in dem roten Kästchen mehr (+), weniger (-) oder gleichviele (=) wie in dem gelben? Kreise das richtige Symbol ein.

Male die Bilder an.

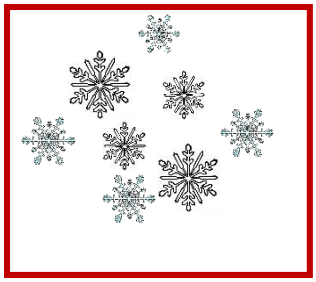

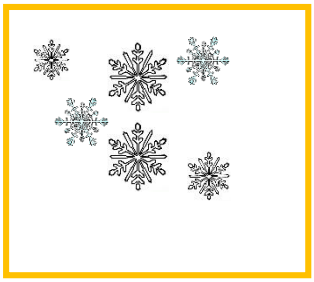

+ - =

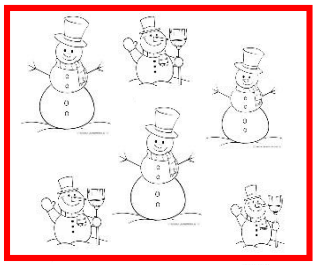

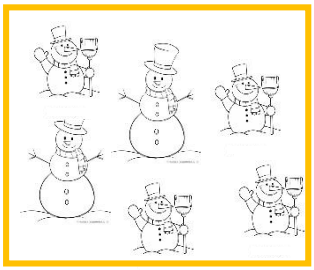

+ - =

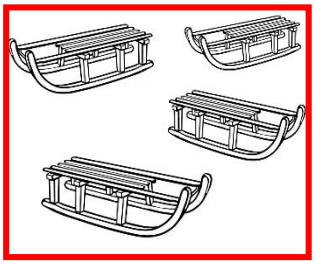

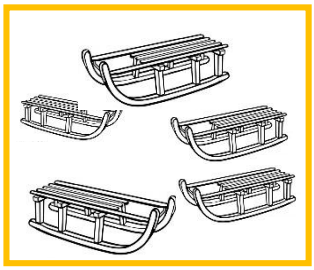

+ - =

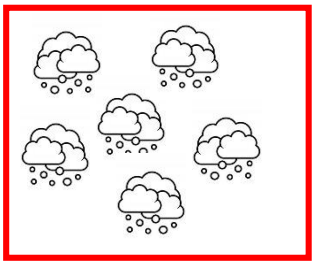

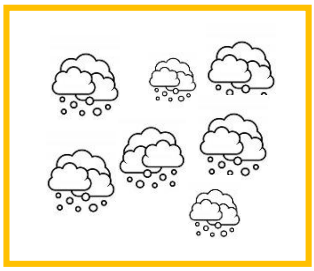

+ - =

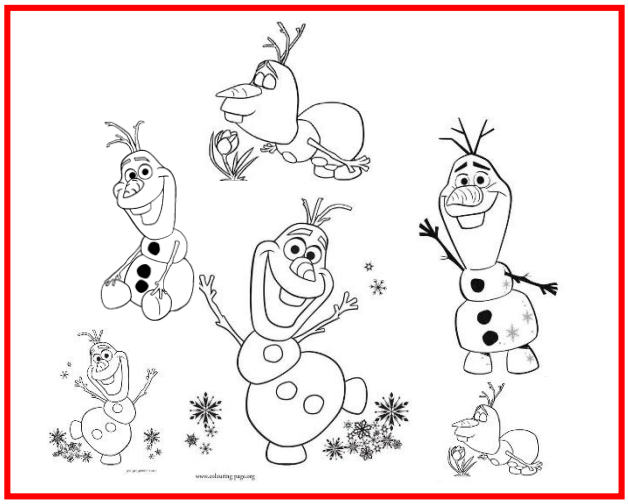

+

-

=

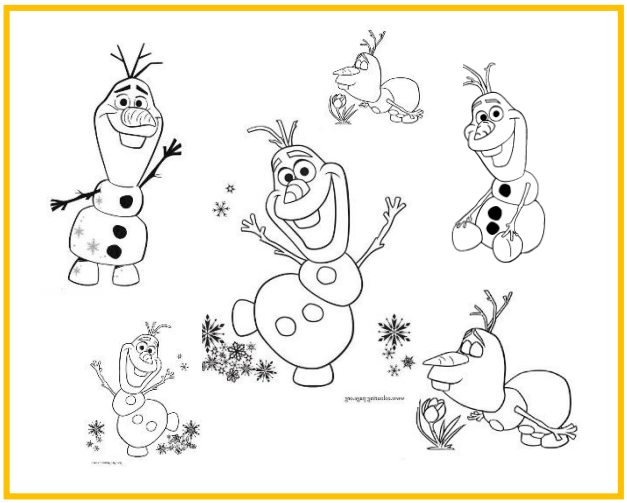

Name: _____